Day : _____ Date : _____

Activity 4

Trace and compare the two numbers in each row.

Point and read

8 is more / less than 5

1 is more / less than 3

5 is more / less than 9