Day : _____ Date : _____

Activity 26

Halves and Fourths.

Point and read

Colour **one** of the two parts

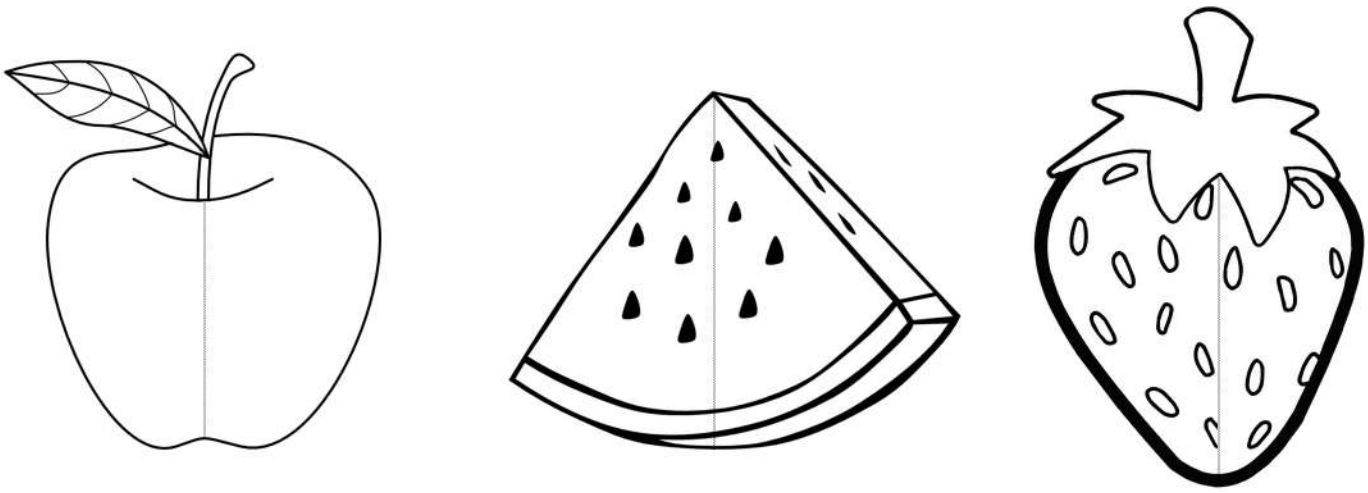

Colour **one** of the four parts

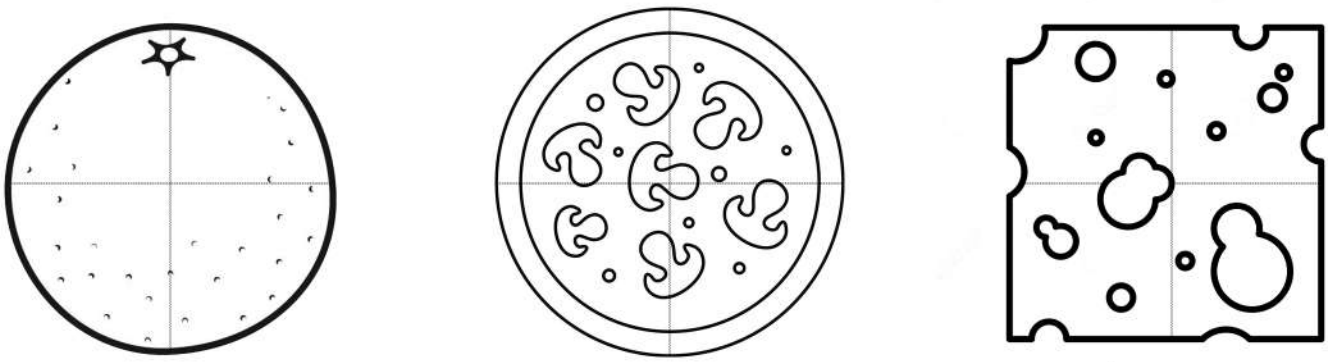