Day : _____ Date : _____

Activity 9

Count the number of objects and circle the number on the right.

Point and read

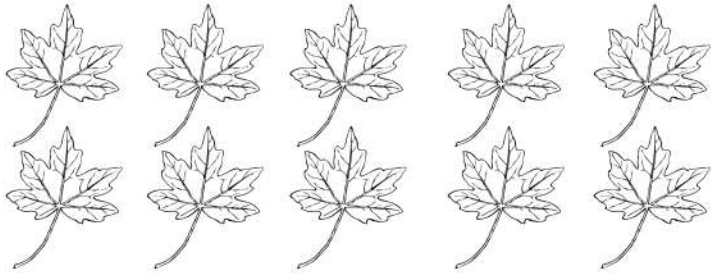

10 6 8

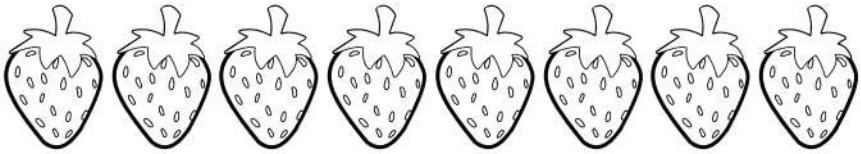

7 8 9

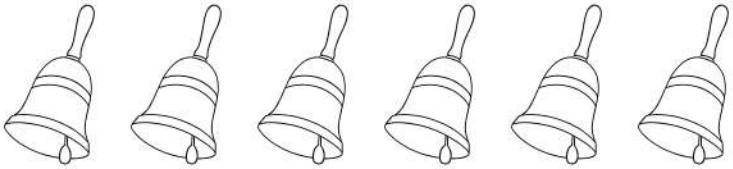

6 7 5

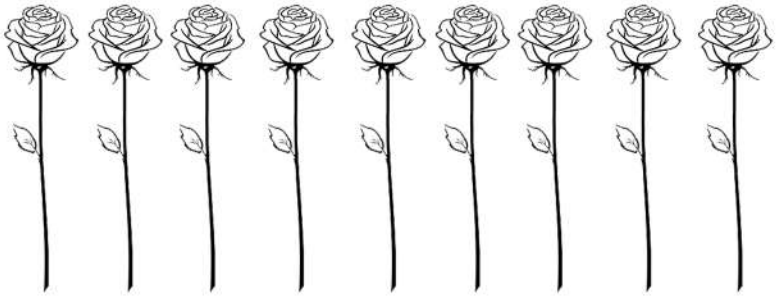

8 7 9

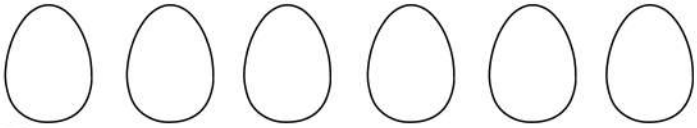

6 9 8