Day : _____ Date : _____

Activity 6

Measure each object to the nearest centimetre.

Point and read

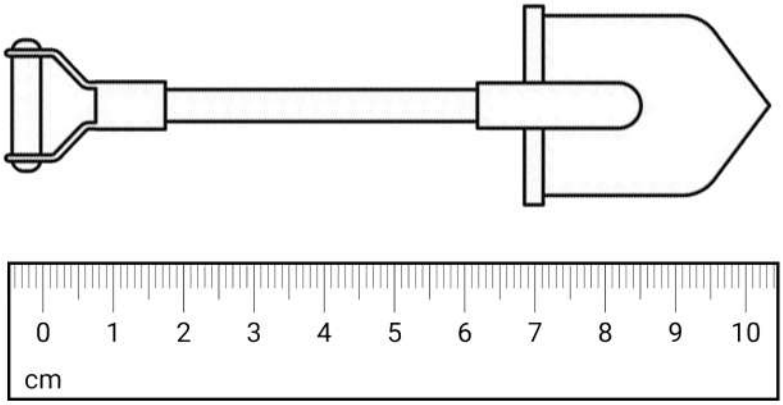

centimetres

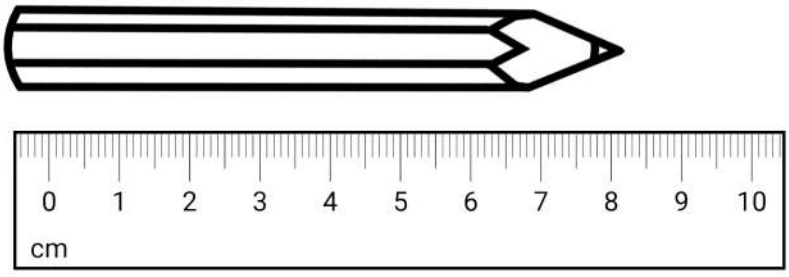

centimetres

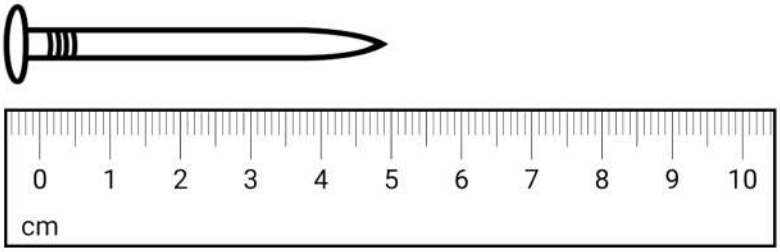

centimetres

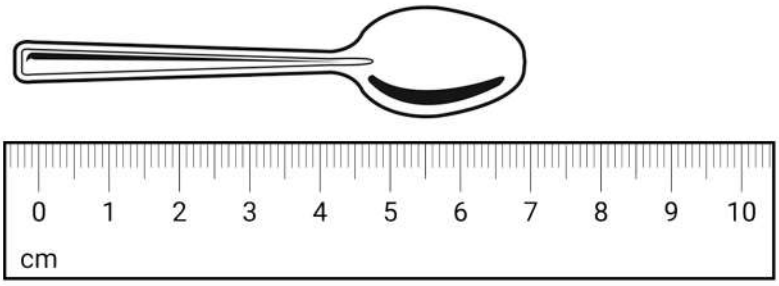

centimetres