Day : _____ Date : _____

Activity 25

Circle the fruits that weigh more.

Point and read

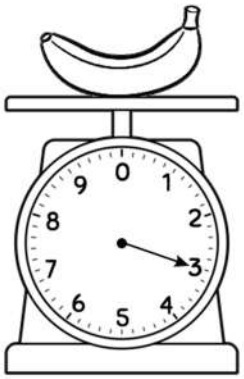

kilogram

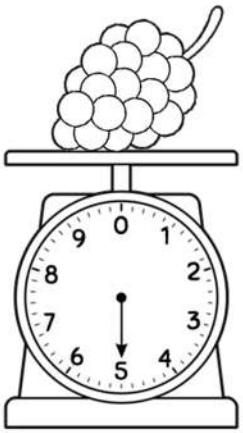

kilogram

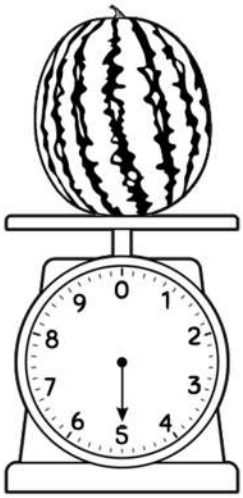

kilogram

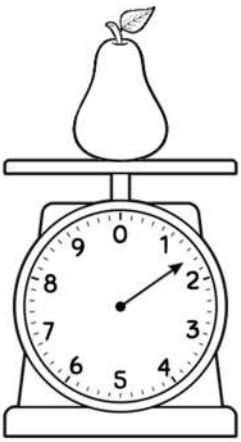

kilogram

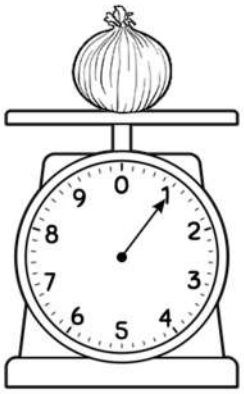

kilogram

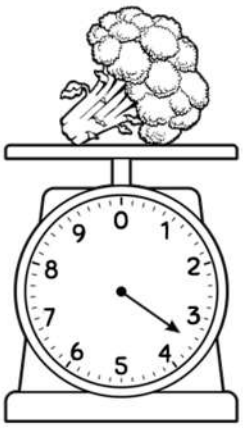

kilogram

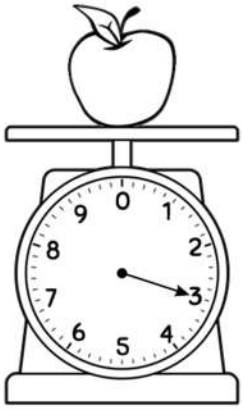

kilogram

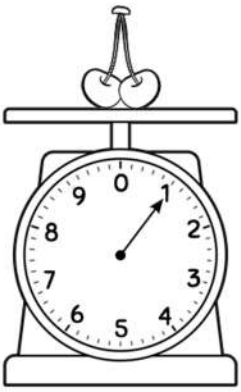

kilogram