Day : _____ Date : _____

Activity 12

Write the number of centimeters.

Point and read

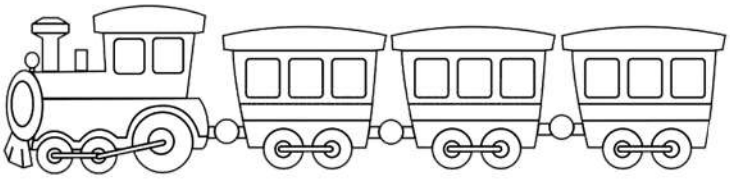

centimetres

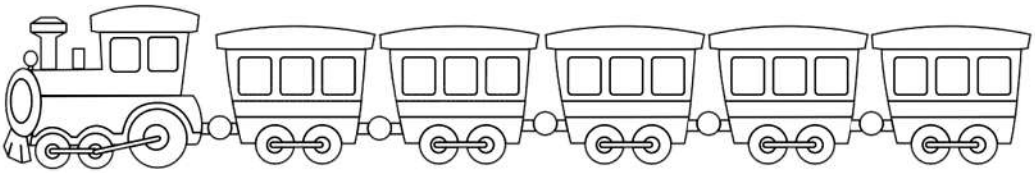

centimetres

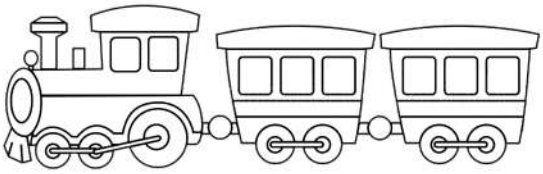

centimetres

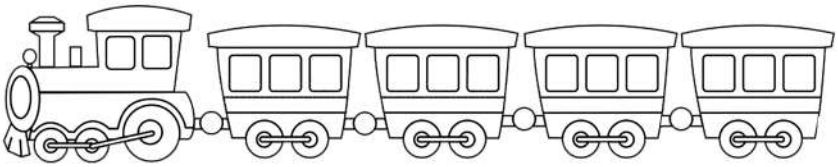

centimetres

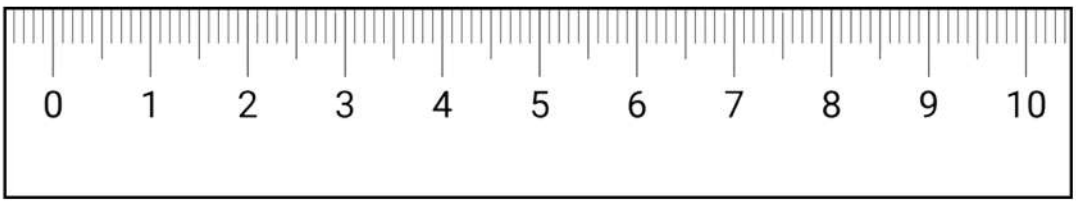