Day : _____ Date : _____

Activity 11

Write the number of centimeters.

Point and read

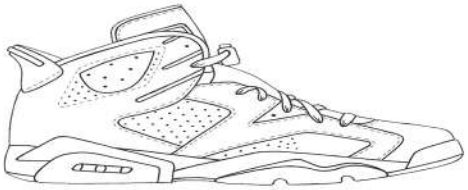

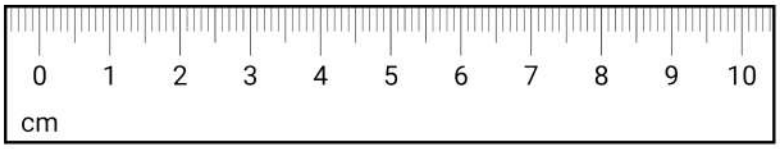

centimetres

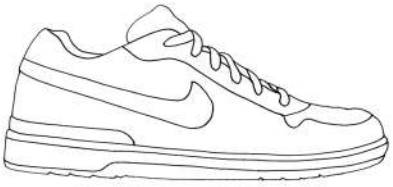

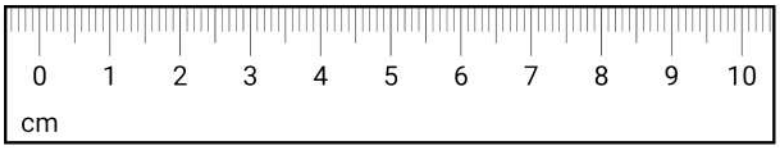

centimetres

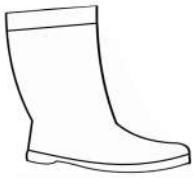

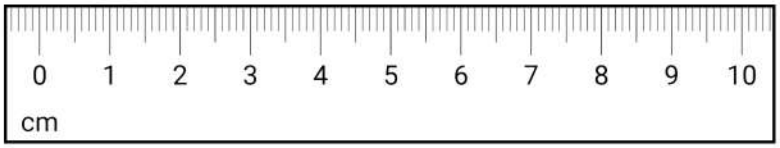

centimetres

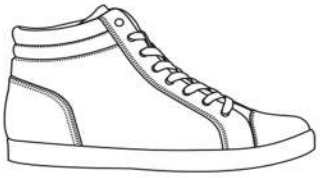

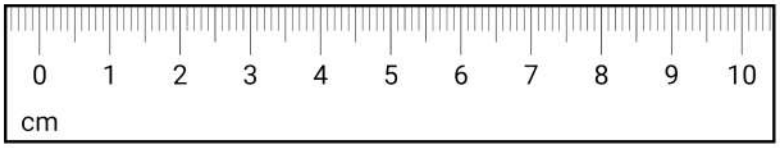

centimetres